Paper Reference ANM10/1A
Pearson Edexcel Award

Number and Measure
Level 1
Section A (Calculator)

Diagram Booklet

In the boxes below, write your name, centre number and candidate number.

Surname					
Other names					
Centre Number					
Candidate Number					

V66131RA

Pearson

INSTRUCTIONS

There may be spare copies of some diagrams in case you need them.

THIS DIAGRAM BOOKLET MUST BE RETURNED WITH THE QUESTION PAPER AT THE END OF THE EXAMINATION.

Contents

Page

4 Question 1(a)

5 Question 1(b)

6 Question 1(b) (Spare copy)

7 Question 9

8 Question 9 (Spare copy)

9 Question 10

10 Question 11

11 Question 11 (Spare copy)

12 Question 12

13 Question 12 (Spare copy)

14 Question 13

15 Question 15

16 Question 16

Question 1(a)

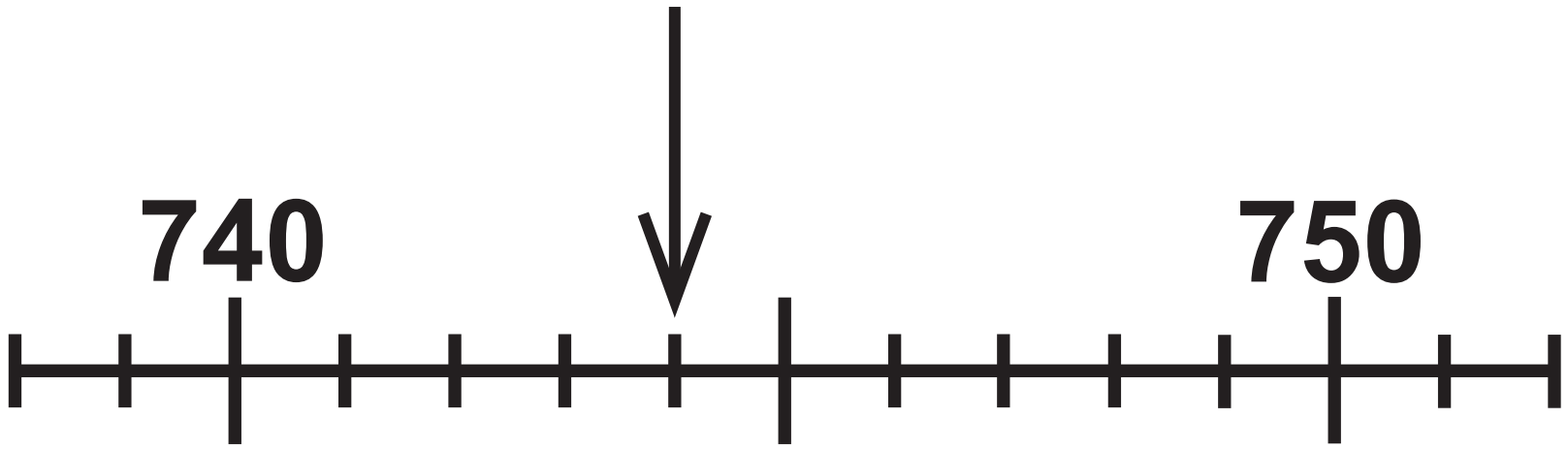

Question 1(b)

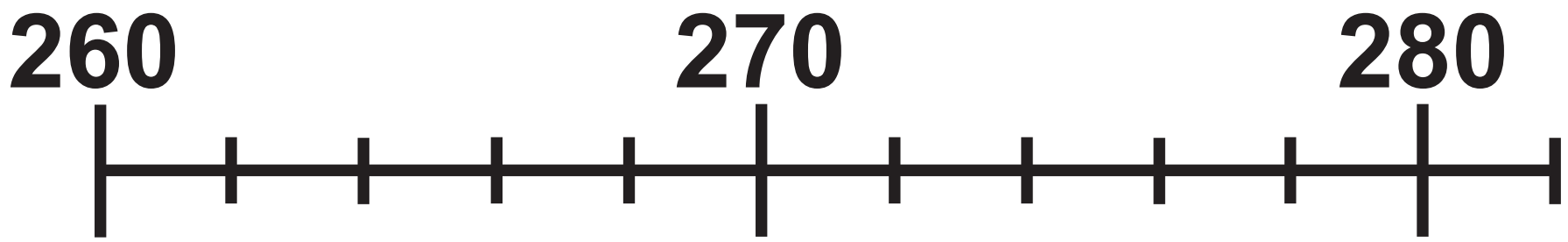

Question 1(b)

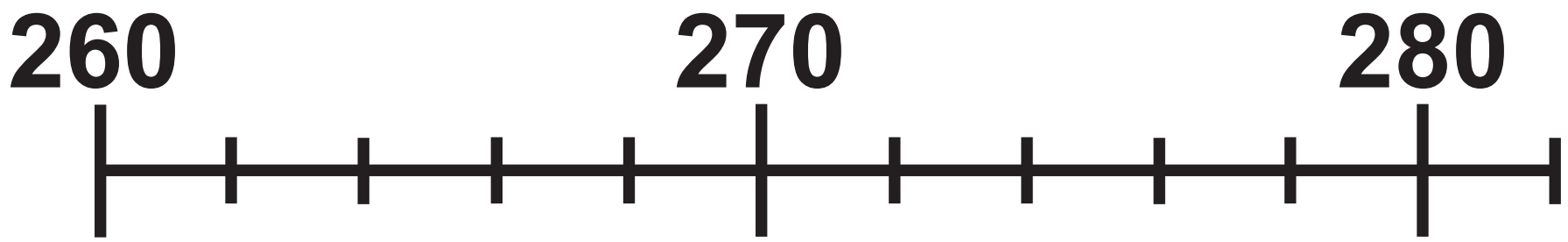

Question 9

October 2019						
Sun	Mon	Tue	Wed	Thu	Fri	Sat
		1	2	3	4	5
6	7					

Question 9

October 2019						
Sun	Mon	Tue	Wed	Thu	Fri	Sat
		1	2	3	4	5
6	7					

Question 10

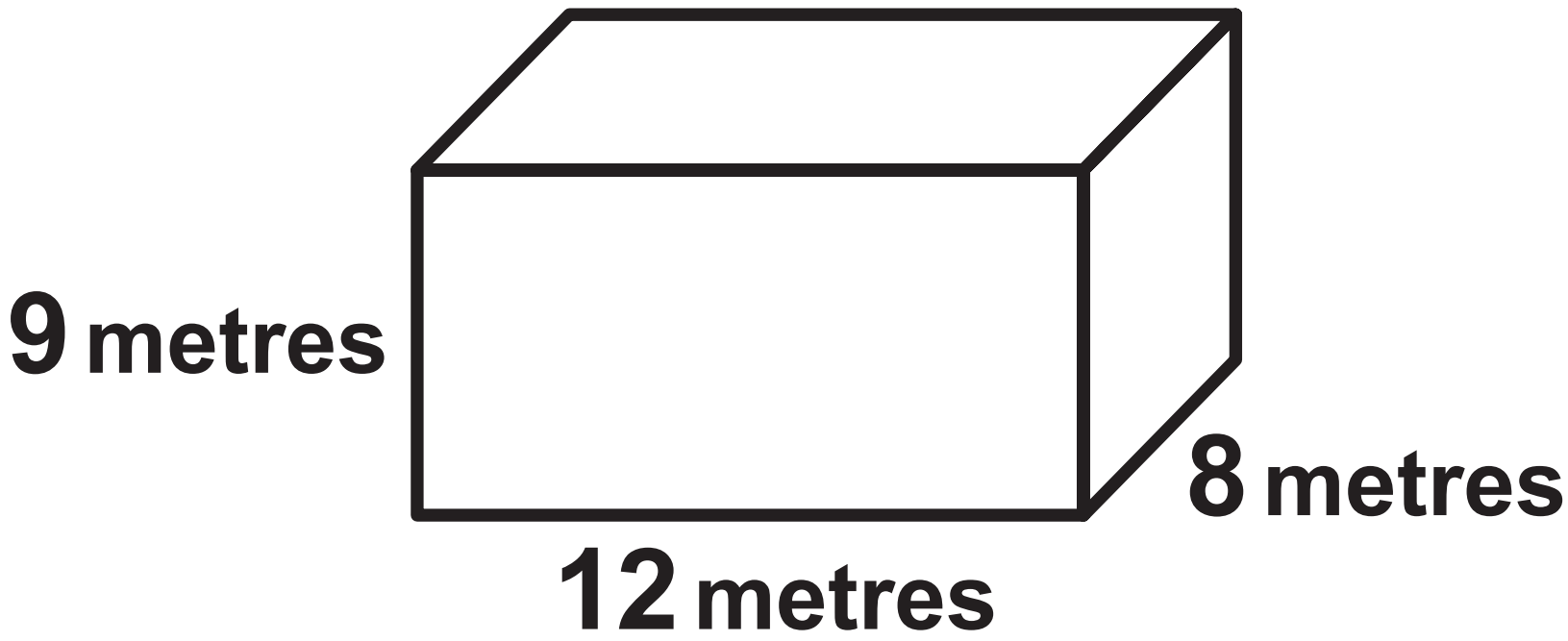

Question 11

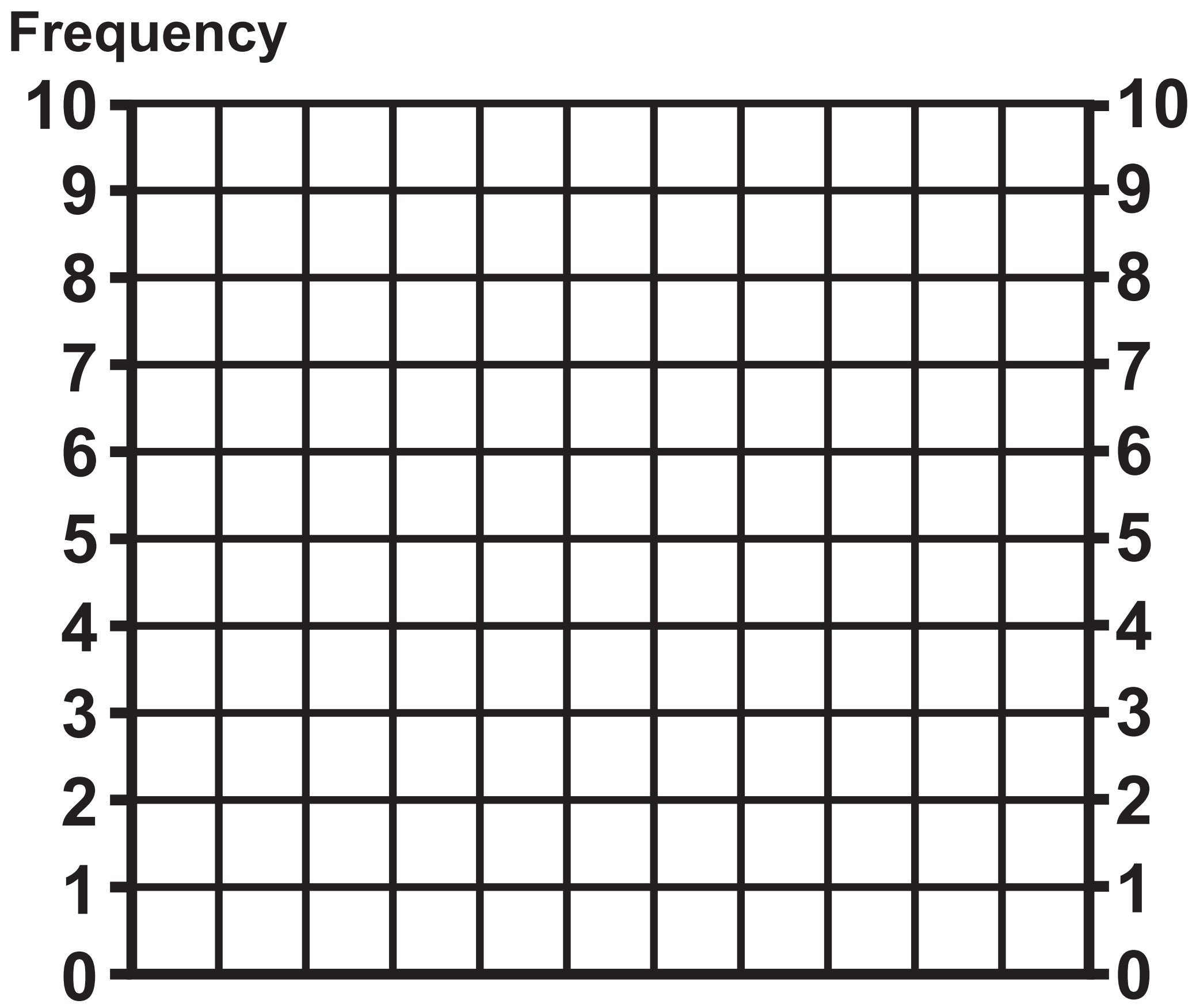

Question 11

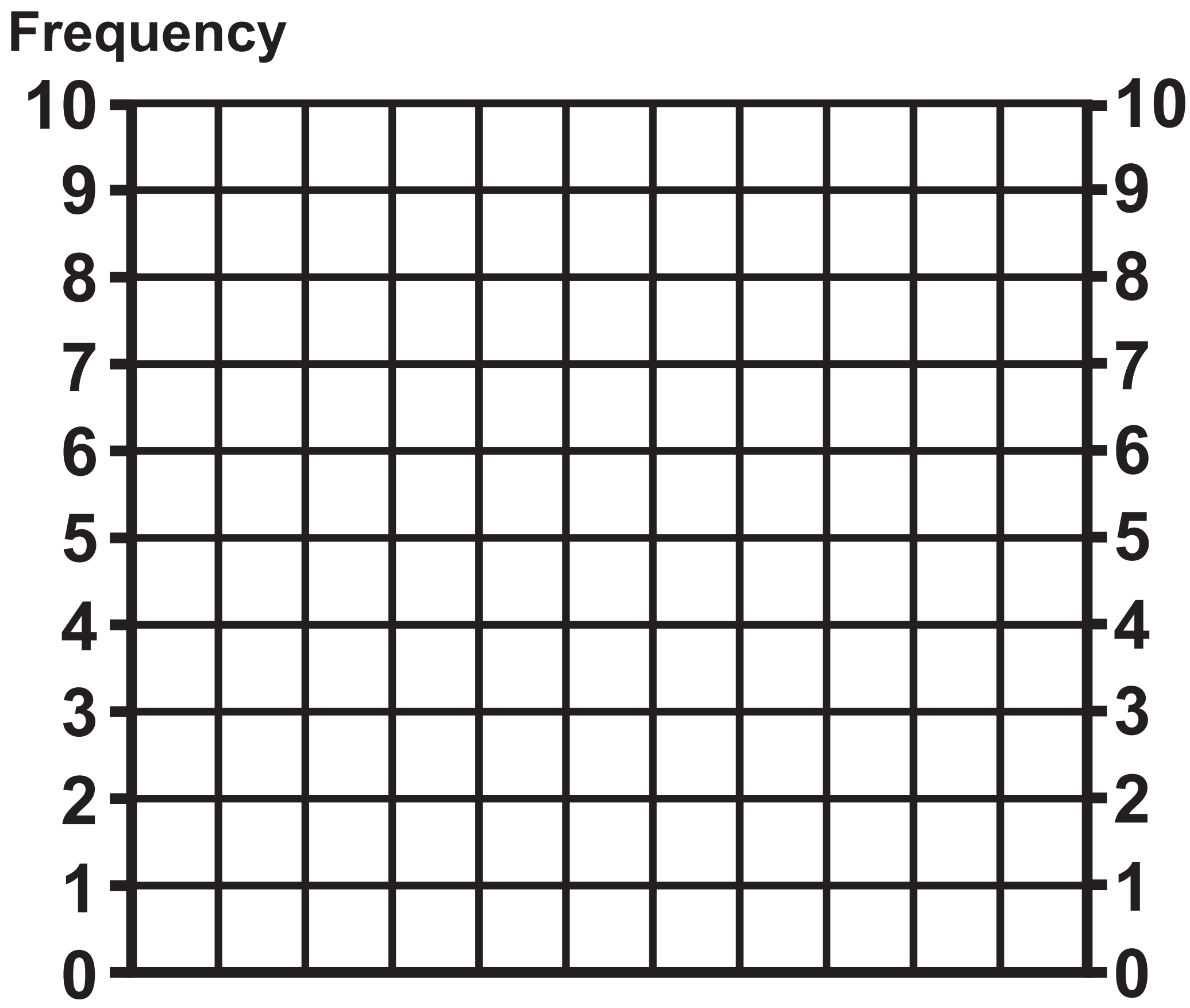

Question 12

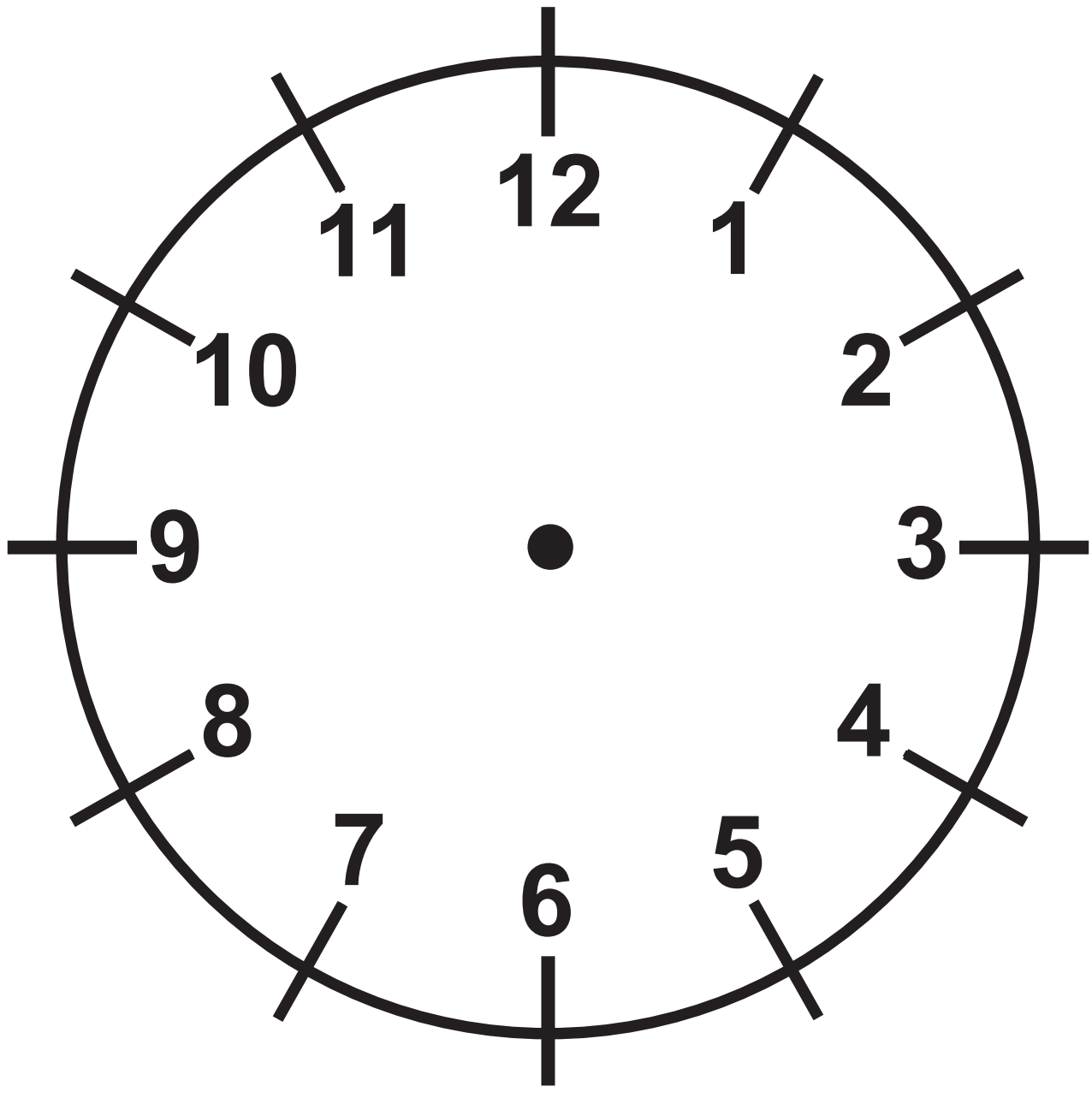

Question 12

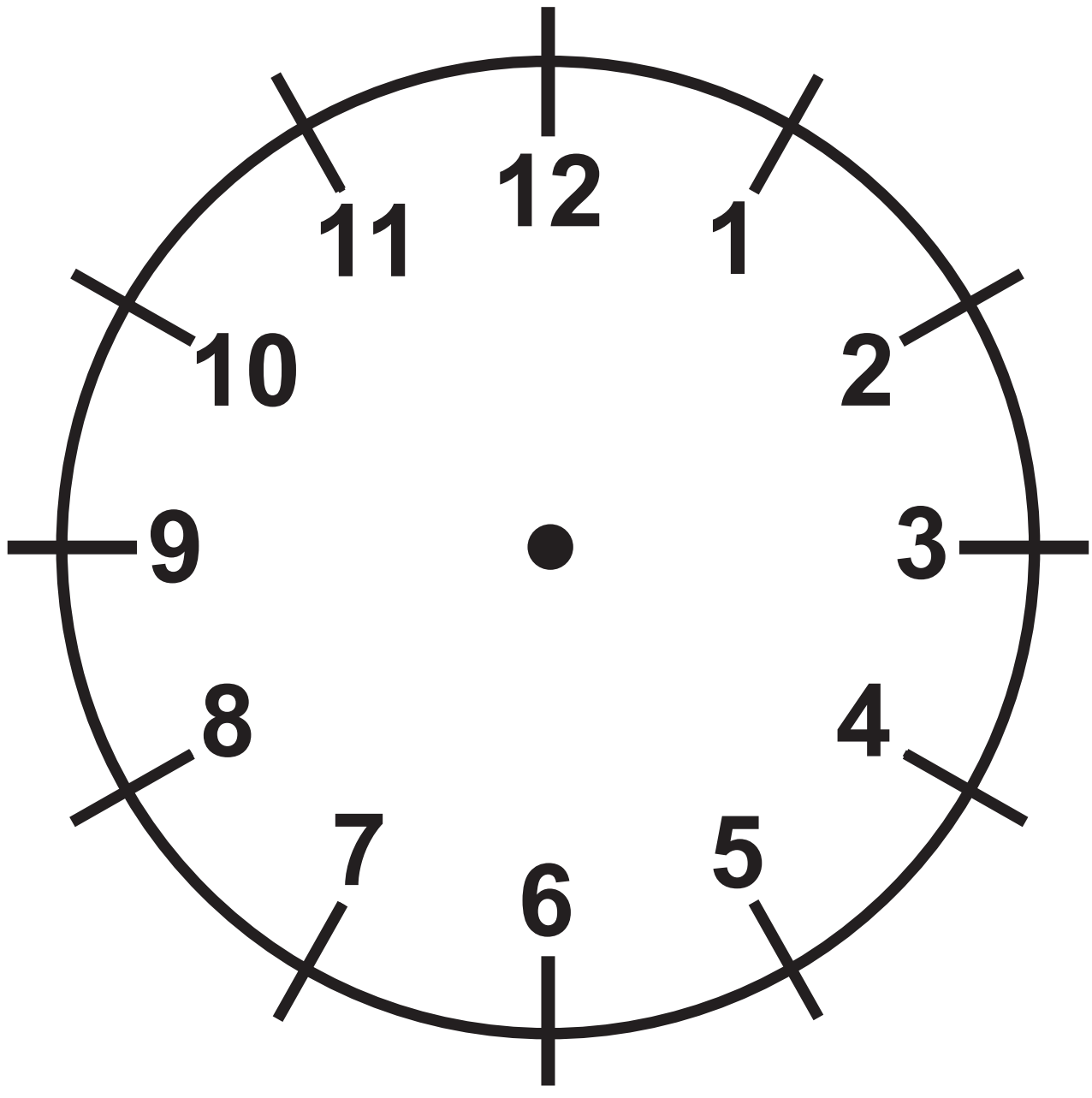

Question 13

Make of lawn mower	Cost	Power	Weight
Toughmow	£109	1400 W	12 kg
Mower 4U	£269	1500 W	13 kg
Qualitymow	£96	1300 W	11 kg
Perfectgrass	£145	1200 W	12 kg
Hovertrim	£99	1150 W	10 kg

Question 15

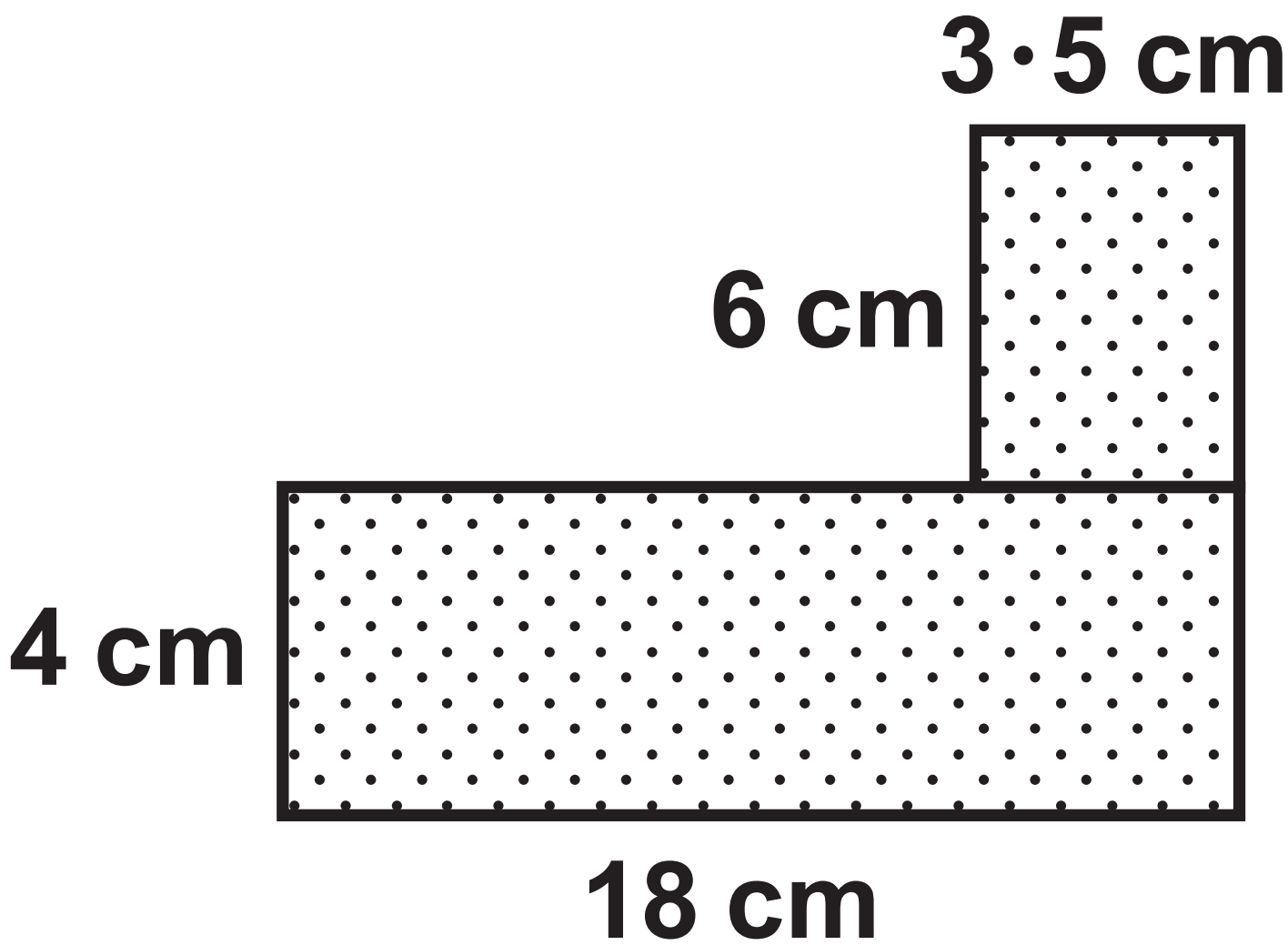

Question 16

WATER COMPANY

Water bill for 14 June 2019 – 16 December 2019

New reading on 16 December 2019 **783 m^3**

Previous reading on 14 June 2019 **690 m^3**

Volume of water used _____ m^3

Cost of water **£3·25 per m^3**